www.PapaCambridge.com

UNIVERSITY OF CAMBRIDGE INTERNATIONAL EXAMINATIONS

GCE Ordinary Level

2059 PAKISTAN STUDIES

2059/02 **Paper 2**

Due to a security breach we required all candidates in Pakistan who sat the paper for 2059/02 to attend a re-sit examination in June 2013. Candidates outside of Pakistan sat only the original paper and were not involved in a re-sit.

UNIVERSITY of CAMBRIDGE
International Examinations

www.PapaCambridge.com

UNIVERSITY OF CAMBRIDGE INTERNATIONAL EXAMINATIONS
General Certificate of Education Ordinary Level

CANDIDATE NAME

CENTRE NUMBER | | | | | |

CANDIDATE NUMBER | | | | |

PAKISTAN STUDIES **2059/02**

Paper 2 The Environment of Pakistan **May/June 2013**

1 hour 30 minutes

Candidates answer on the Question Paper.

Additional Materials: Insert

READ THESE INSTRUCTIONS FIRST

Write your Centre number, candidate number and name in the spaces provided.
Write in dark blue or black pen.
Do not use staples, paper clips, highlighters, glue or correction fluid.
DO **NOT** WRITE IN ANY BARCODES.

Answer any **three** questions.
The Insert contains Photograph A for Question 1, Photographs B, C and D for Question 3.

The Insert is **not** required by the Examiner.
The number of marks is given in brackets [ ] at the end of each question or part question.

This document consists of **21** printed pages and **3** blank pages.

DC (CW/JG) 64436/6
© UCLES 2013

UNIVERSITY of CAMBRIDGE International Examinations

www.PapaCambridge.com

1

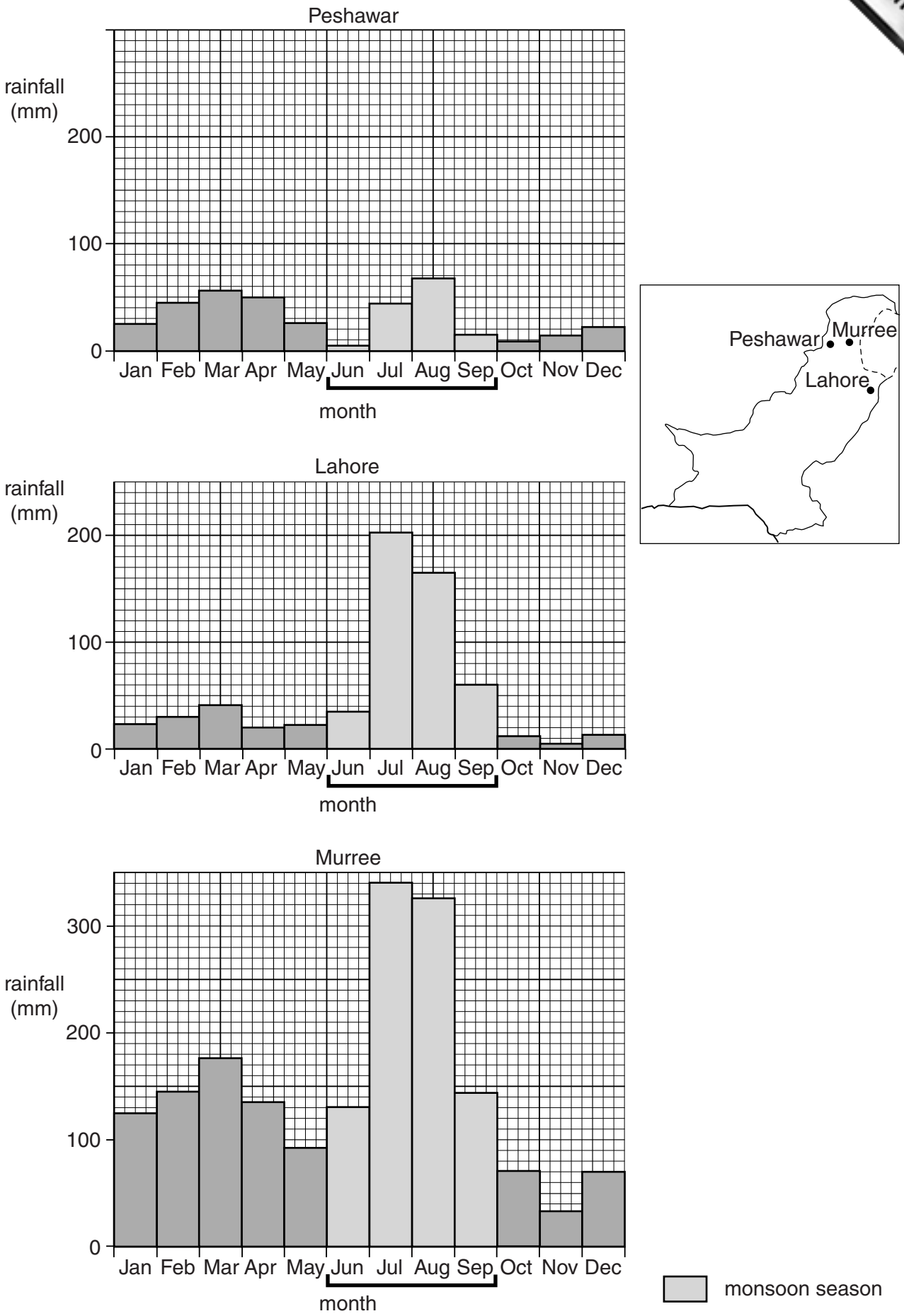

Fig. 1

(a) Study Fig. 1, which shows the rainfall of three cities in northern Pakistan.

© UCLES 2013

www.PapaCambridge.com

(i) For each of the following cities state the maximum rainfall and the month in which it falls.

Peshawar rainfall ..... month .....

Lahore rainfall ..... month .....

Murree rainfall ..... month ..... [3]

(ii) Compare the amount and pattern of rainfall in Lahore and Peshawar **during the monsoon season**.

.....

.....

.....

.....

.....

..... [3]

(iii) Explain how the monsoon winds bring rainfall to northern Pakistan.

.....

.....

.....

.....

.....

.....

.....

..... [4]

(iv) Suggest **two** reasons why Murree has a higher rainfall than Lahore and Peshawar.

reason 1 .....

.....

reason 2 .....

..... [2]

© UCLES 2013

www.PapaCambridge.com

(b) **(i)** Circle **three** of the phrases below that describe a semi-arid climate.

HIGH EVAPOTRANSPIRATION HIGH HUMIDITY

HOT DAYS AND COLD NIGHTS RELIABLE RAINFALL

THUNDERSTORMS LOW EVAPOTRANSPIRATION

[3]

(ii) Study Photograph A (Insert).

Explain how the ground surface and the vegetation show that this is an area of low rainfall.

.....

.....

.....

.....

.....

.....

.....

.....

.....

.....[4]

© UCLES 2013

www.PapaCambridge.com

(c) Explain the benefits and problems of high rainfall on **either** farming **or** road travel.

Circle your choice. FARMING ROAD TRAVEL

benefits .....

.....

.....

.....

.....

.....

.....

.....

problems .....

.....

.....

.....

.....

.....

.....

..... [6]

[Total: 25]

www.PapaCambridge.com

2

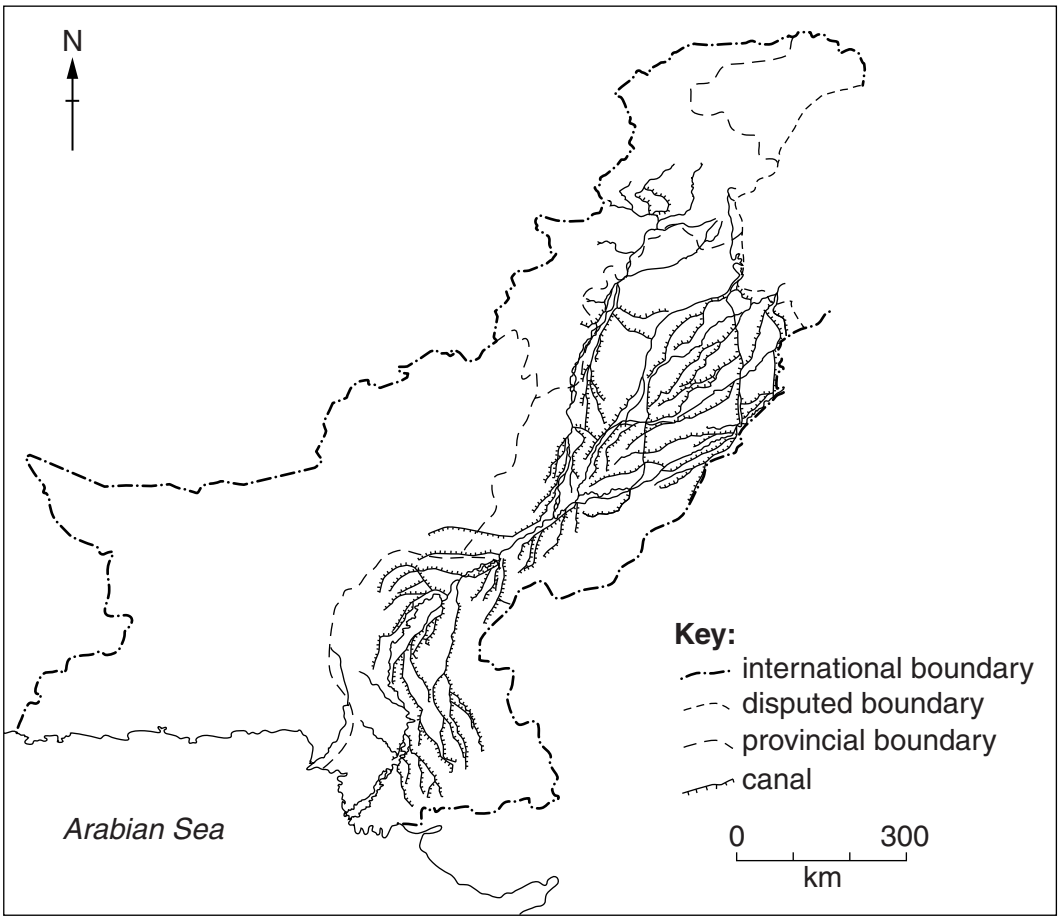

Fig. 2

(a) Study Fig. 2, which shows the perennial canal system in Pakistan.

Describe the distribution of the perennial canals.

.....

.....

.....

.....

.....

.....

.....

.....

.....

..... [4]

© UCLES 2013

www.PapaCambridge.com

(b) Name **three** types of irrigation, other than perennial canals, used in Pakistan. [illegible] briefly how each type works.

1 .....

.....

.....

2 .....

.....

.....

3 .....

.....

..... [6]

(c) Explain how a perennial supply of water can damage farmland.

.....

.....

.....

.....

.....

.....

.....

.....

.....

..... [4]

www.PapaCambridge.com

(d)

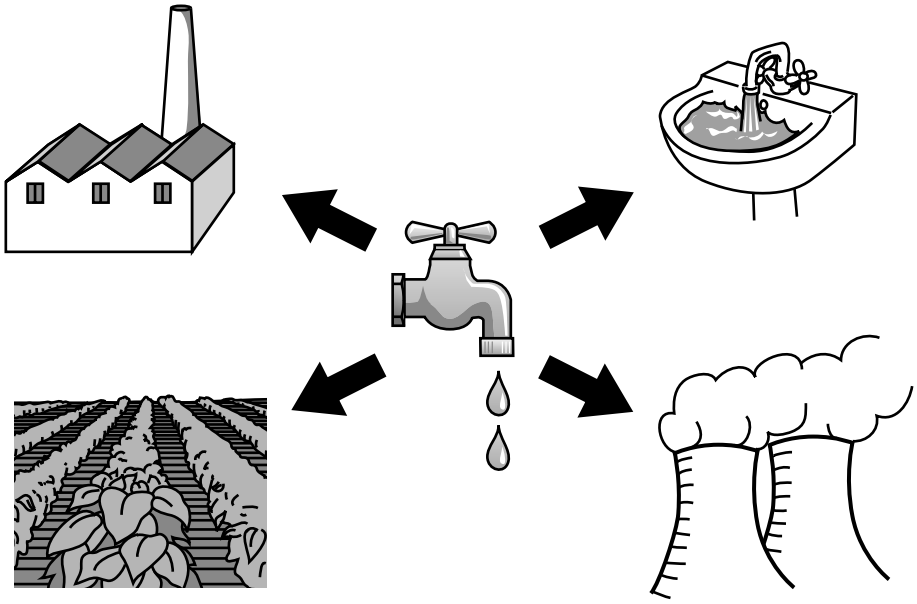

Fig. 3

Study Fig. 3, which shows the main users of water in the Punjab.

Name **two** conflicting users of water supplies in the Punjab shown on Fig. 3. Explain briefly why each user thinks that they should have more water.

users 1 ..... 2 .....

reason for user 1 needing more water

.....

.....

.....

.....

.....

reason for user 2 needing more water

.....

.....

.....

.....

..... [5]

© UCLES 2013

www.PapaCambridge.com

(e) To what extent is it possible to increase water supply in Pakistan?

.....

.....

.....

.....

.....

.....

.....

.....

.....

.....

.....

.....

.....

.....

.....

.....[6]

[Total: 25]

© UCLES 2013

www.PapaCambridge.com

3 **(a)** **(i)** Study Photographs B, C and D (Insert).

Name the crops shown in each photograph and give a use of each within Pakistan.

	Name	Use
B	.....	.....
C	.....	.....
D	.....	.....

[3]

(ii) With reference to **one** of the crops named in **(a)(i)**, explain the meaning of the term cash crop farming.

crop .....

.....

.....

.....[2]

(b) **(i)** Place the following processes in the correct order.

SOWING SEEDS PLOUGHING HARVEST WEEDING

....

[1]

(ii) With reference to your answer to **(b)(i)** explain how rice is grown on small-scale farms in Pakistan.

.....

.....

.....

.....

.....

.....

.....

.....

.....

.....

.....

© UCLES 2013

www.PapaCambridge.com

.....

.....

.....

.....

.....[6]

(c)

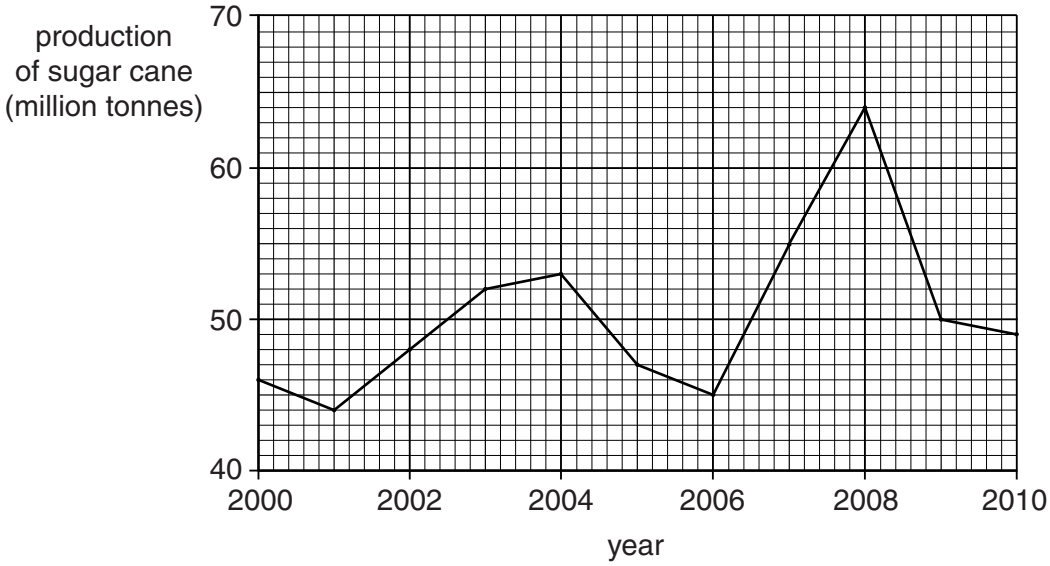

Fig. 4

Study Fig. 4, which shows sugar cane production in Pakistan.

(i) What was the highest annual production, and in which year did it occur?

production ..... year .....[2]

(ii) By how much did production decrease between 2008 and 2010?

.....[1]

© UCLES 2013

www.PapaCambridge.com

(iii) Explain why the production of agricultural crops varies **from year to year**.

.....

.....

.....

.....

.....

.....

.....

.....

.....

..... [4]

(d) To what extent could the improvement of road, rail and air transport improve the distribution of food supplies in Pakistan?

.....

.....

.....

.....

.....

.....

.....

.....

.....

.....

.....

.....

.....

.....

.....

..... [6]

[Total: 25]

© UCLES 2013

www.PapaCambridge.com

Question 4 begins on page 14.

© UCLES 2013

www.PapaCambridge.com

4

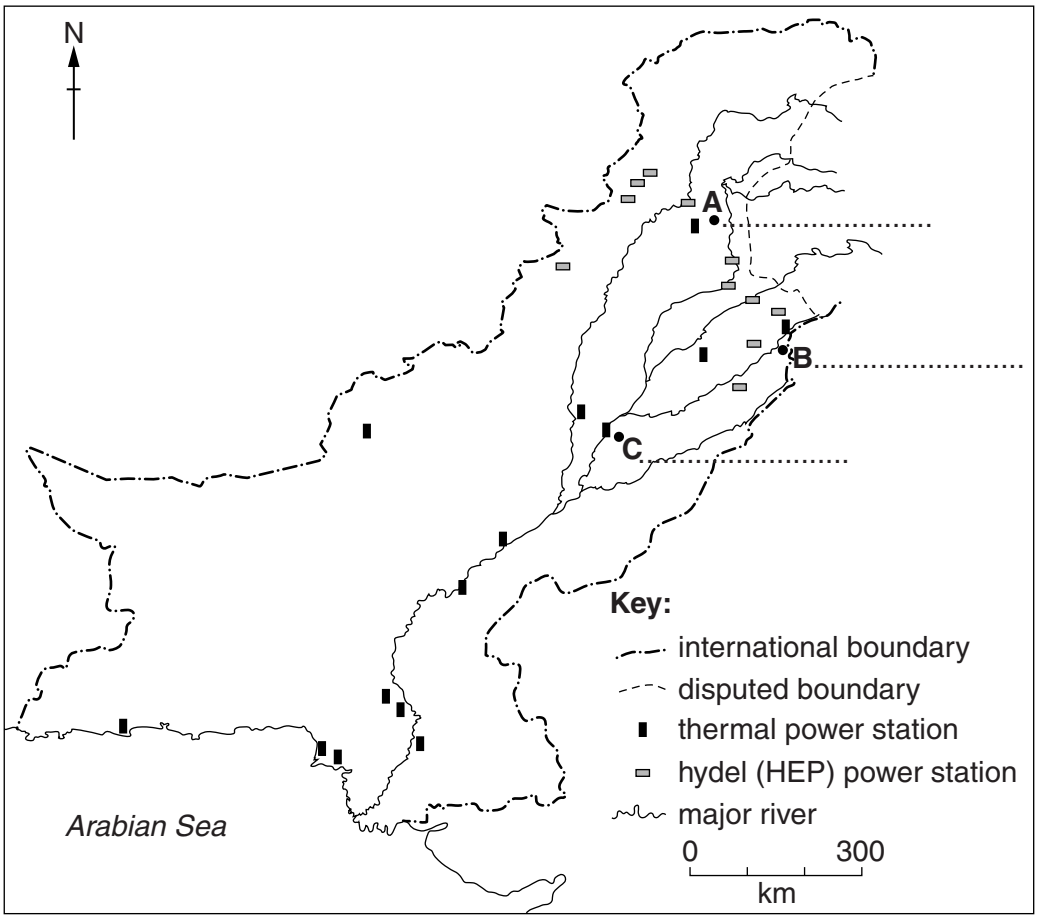

Fig. 5

(a) Study Fig. 5, which shows thermal and hydel (HEP) power stations in Pakistan.

(i) Name the cities **A**, **B** and **C**.

A .....

B .....

C ..... [3]

© UCLES 2013

www.PapaCambridge.com

(ii) Compare the distribution of thermal and hydel (HEP) power stations.

.....

.....

.....

.....

.....

.....

.....

..... [4]

(iii) Explain why **these two** different types of power station are built in different areas in Pakistan.

.....

.....

.....

.....

.....

.....

.....

.....

.....

..... [4]

(b) Explain why the supply of electricity is not reliable in many parts of Pakistan.

.....

.....

.....

.....

.....

.....

.....

.....

.....

..... [4]

© UCLES 2013

www.PapaCambridge.com

(c)

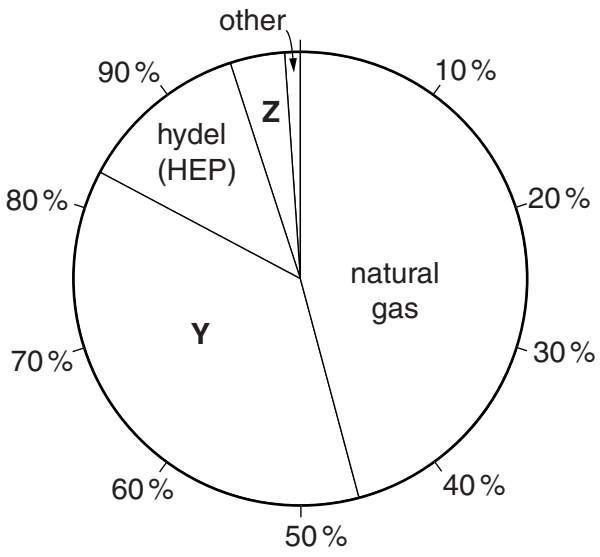

Fig. 6

Study Fig. 6, which shows the percentages of fuels used for electricity supply.

(i) Use Fig. 6 to state the percentage of electricity generated from natural gas.

.....[1]

(ii) Name the **two** other fossil fuels **Y** and **Z**, and explain why each is used less than natural gas.

Y ..... **Z** .....

explanation .....

.....

.....

.....

.....

.....[3]

© UCLES 2013

www.PapaCambridge.com

(d) To what extent can the development of renewable energy resources impro[illegible] reliability of electricity supply in Pakistan?

.....

.....

.....

.....

.....

.....

.....

.....

.....

.....

.....

.....

.....

.....

.....

.....

.....[6]

[Total: 25]

www.PapaCambridge.com

5

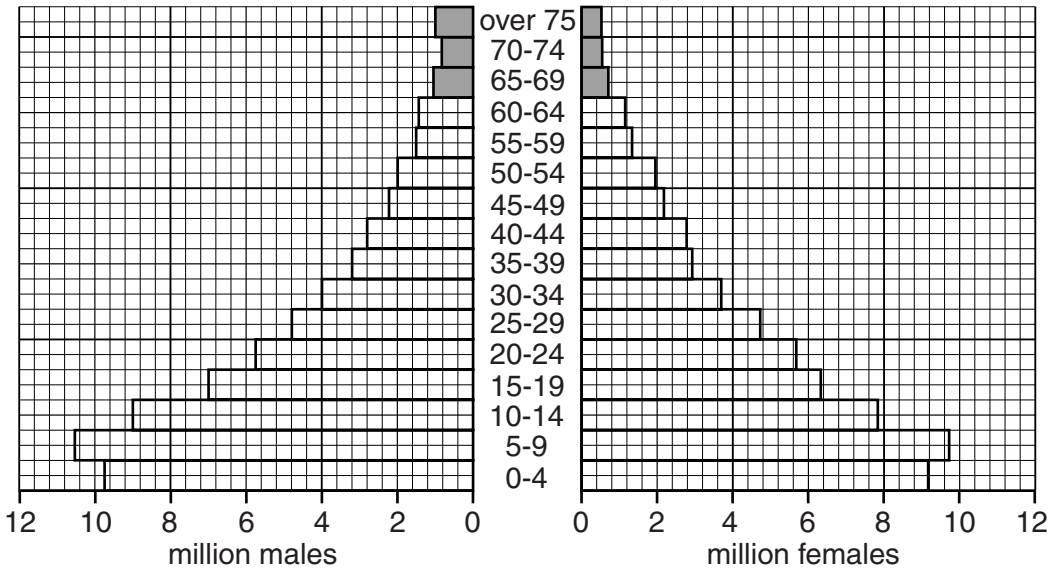

Fig. 7

(a) Study Fig. 7, which shows a population pyramid for Pakistan.

(i) What is the age range of the shaded portion of the population?

.....[1]

(ii) Estimate how many people there are in this sector of the population.

4 million 5 million 6 million?

Circle the correct answer. [1]

(iii) Why is this figure likely to increase in the next 20 years?

.....

.....

.....

.....[2]

(iv) What pressures will this increase put on the working population?

.....

.....

.....

.....

.....

.....[2]

© UCLES 2013

www.PapaCambridge.com

(b) **(i)** Estimate how many children aged under 5 are shown on Fig. 6.

.....[1]

(ii) Explain why the birth rate of Pakistan is very high.

.....

.....

.....

.....

.....

.....

.....

.....[4]

(iii) Explain how better health and education provision can reduce the birth rate in Pakistan.

.....

.....

.....

.....

.....

.....

.....

.....

.....

.....

.....

.....

.....

.....[6]

www.PapaCambridge.com

(c)

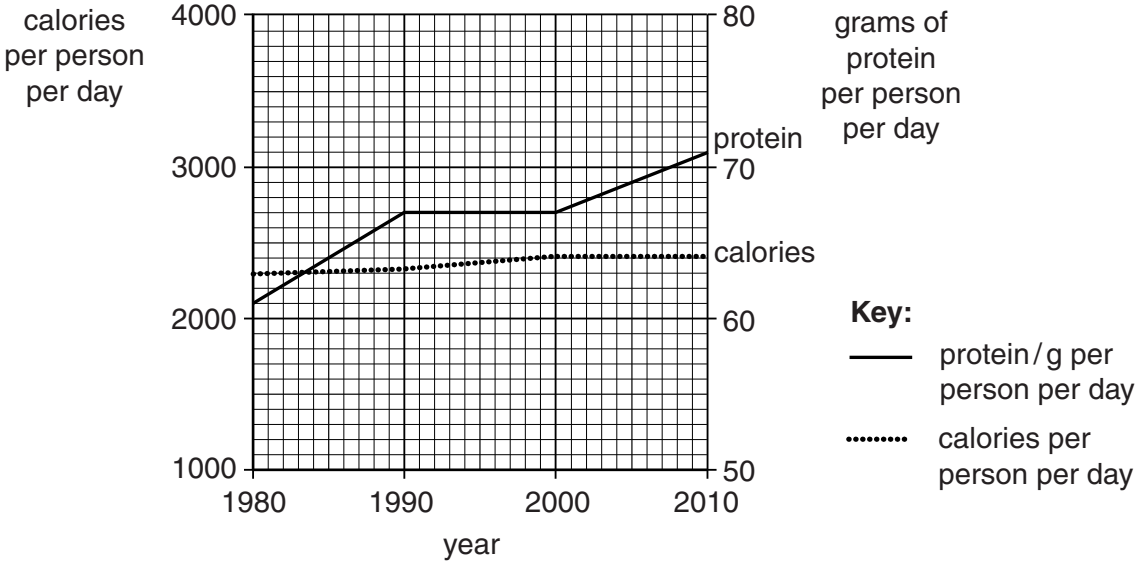

Fig. 8

Study Fig. 8, which shows the calories and grams of protein consumed per pers day in Pakistan.

(i) Compare the increase in food calorie intake with the increase in protein consumption from 1980 to 2010.

.....

.....

.....

.....

.....

..... [2]

© UCLES 2013

www.PapaCambridge.com

(ii) The United Nations (UN) has predicted that the population of Pakistan may [illegible] from 2010 to 2050.

To what extent can Pakistan increase its food supply for this large population?

.....

.....

.....

.....

.....

.....

.....

.....

.....

.....

.....

.....

.....

.....

.....

.....[6]

[Total: 25]

© UCLES 2013

BLANK PAGE

www.PapaCambridge.com

© UCLES 2013

BLANK PAGE

www.PapaCambridge.com

© UCLES 2013

BLANK PAGE

www.PapaCambridge.com

Copyright Acknowledgements:

Photograph B for Question 3 © 1Apix/Alamy
Photograph C for Question 3 © Ref: 155384207; Jodi Jacobson / Getty Images.
Photograph D for Question 3 © Ref: AKXNDN(1); imagebroker / Alamy.

Permission to reproduce items where third-party owned material protected by copyright is included has been sought and cleared where possible. Every reasonable effort has been made by the publisher (UCLES) to trace copyright holders, but if any items requiring clearance have unwittingly been included, the publisher will be pleased to make amends at the earliest possible opportunity.

University of Cambridge International Examinations is part of the Cambridge Assessment Group. Cambridge Assessment is the brand name of University of Cambridge Local Examinations Syndicate (UCLES), which is itself a department of the University of Cambridge.

© UCLES 2013